Angles of a Feather

Use a protracor to measure the angles of the wings of each of these birds. Write your answers in the space provided.

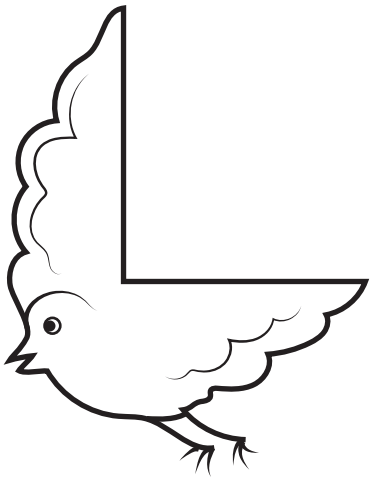

_____

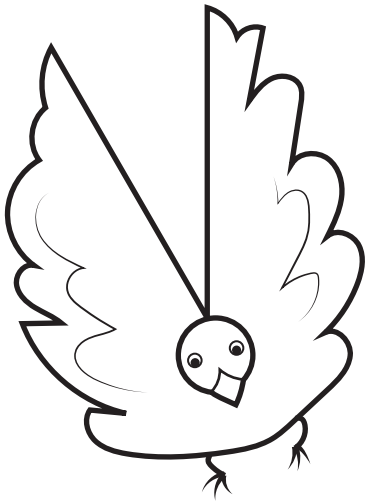

_____

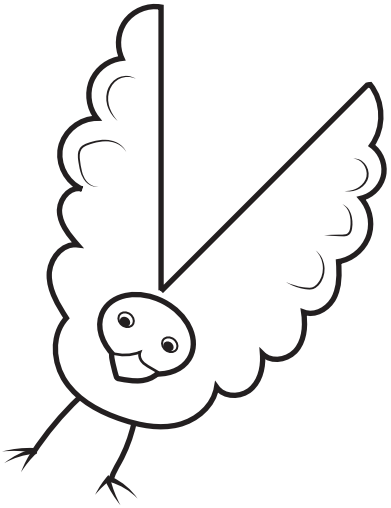

_____

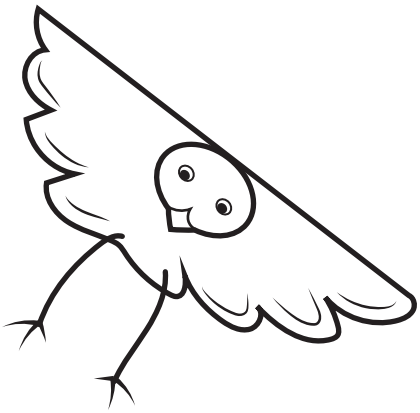

_____

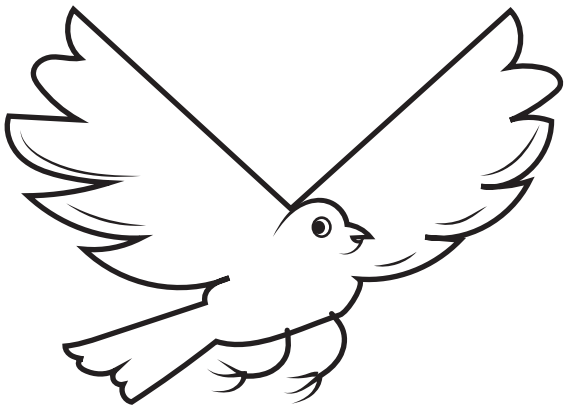

_____

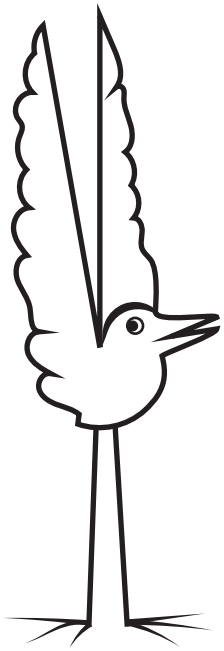

_____